Name:_____**Registration-Nb.:**_____

Exercise UML: Estimation of class diagrams

Given are following class diagrams. Estimate, if they are right or wrong. If the diagrams are wrong describe the error and design a correct class diagram.

Class diagram 1	Review	Correct class diagram
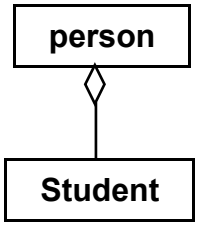	☐ right ☐ wrong. What is wrong?	

Class diagram 2	Review	Correct class diagram
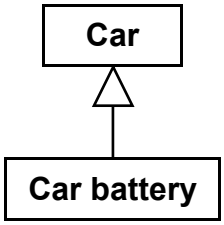	☐ right ☐ wrong. What is wrong?	

Class diagram 3	Review	Correct class diagram
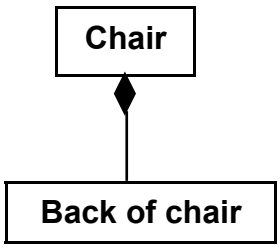	☐ right ☐ wrong. What is wrong?	

Class diagram 4	Review	Correct class diagram
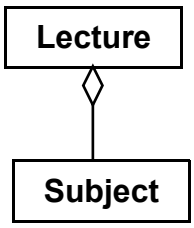	☐ right ☐ wrong. What is wrong?	

Class diagram 5	Review	Correct class diagram
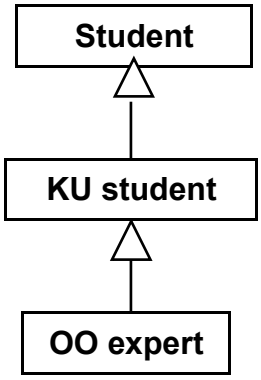	☐ right ☐ wrong. What is wrong?	

Class diagram 6	Review	Correct class diagram
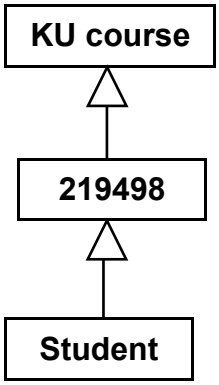	☐ right ☐ wrong. What is wrong?	

Class diagram 7	Review	Correct class diagram
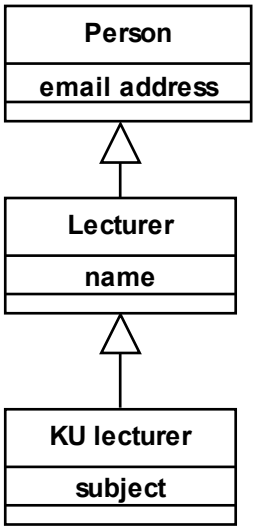	☐ right ☐ wrong. What is wrong?	